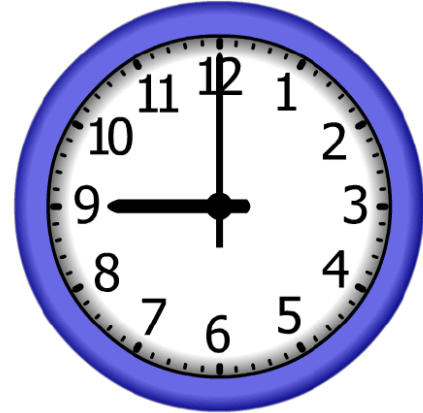


1. Start Time




End Time

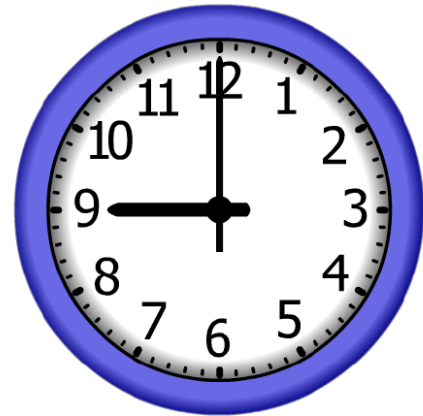


Elapsed Time?

2. Start Time




End Time



Elapsed Time?

3. Start Time



End Time



Elapsed Time?

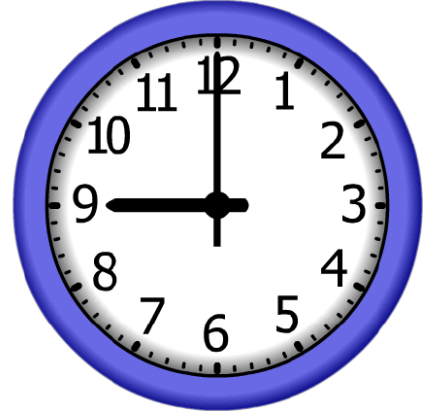
ANSWER KEY

1.

Start Time



End Time




Elapsed Time?

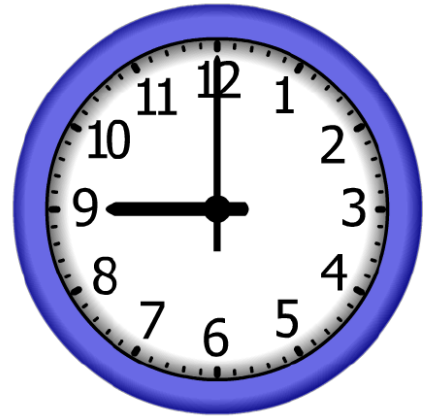
2:00

2.

Start Time



End Time




Elapsed Time?

3:00

3.

Start Time



End Time



Elapsed Time?

5:00