Name:_____ Date:_____

1.

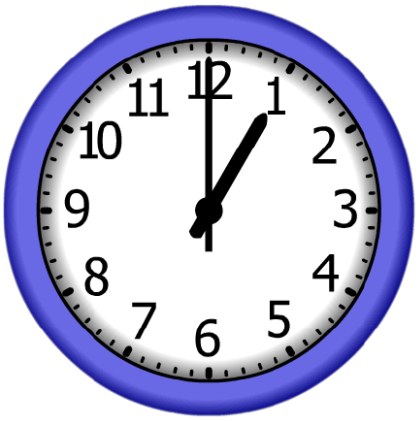

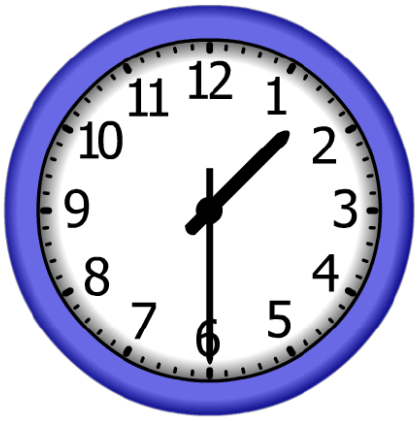

Start Time

Elapsed Time?

End Time

2.

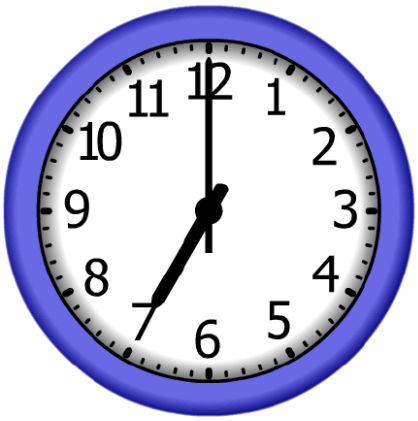

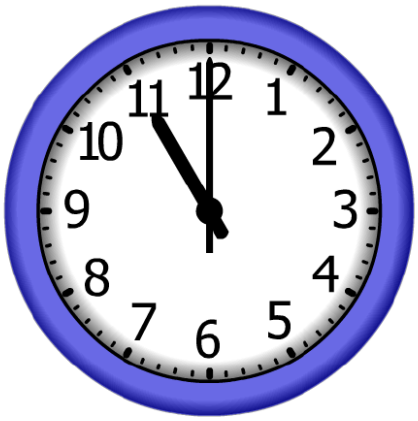

Start Time

Elapsed Time?

End Time

3.

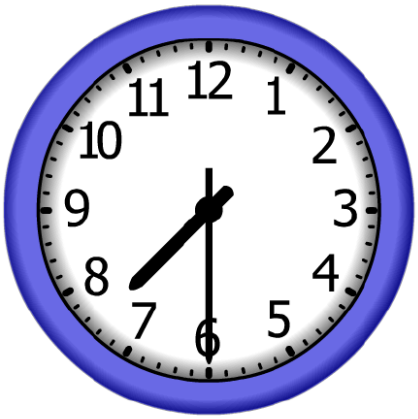

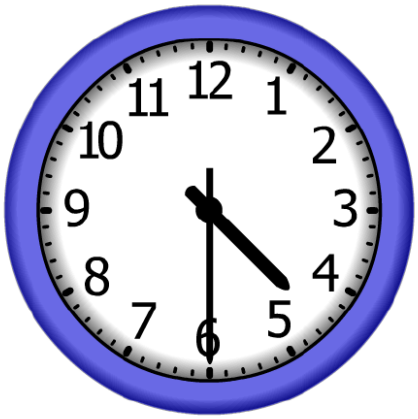

Start Time

Elapsed Time?

End Time

Compliments of www.mathnook.com

# ANSWER KEY

**1.**

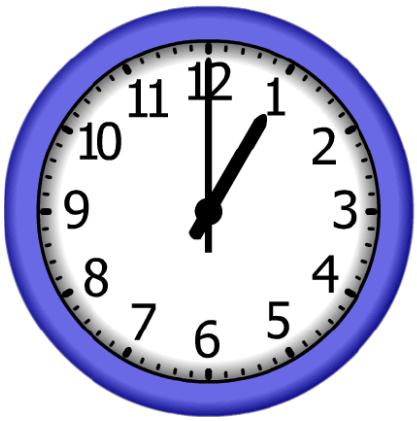

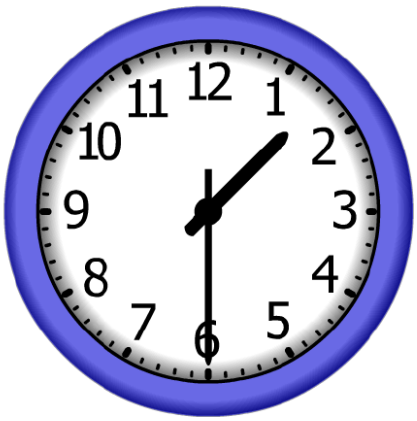

**Start Time**

**Elapsed Time?**

**0:30**

**End Time**

**2.**

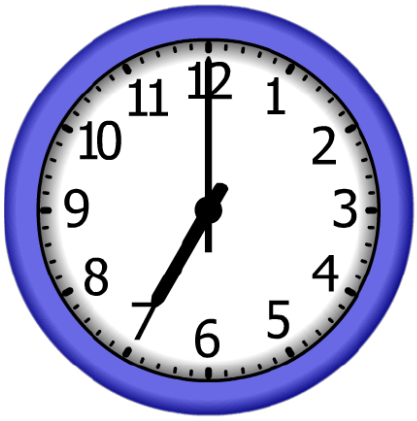

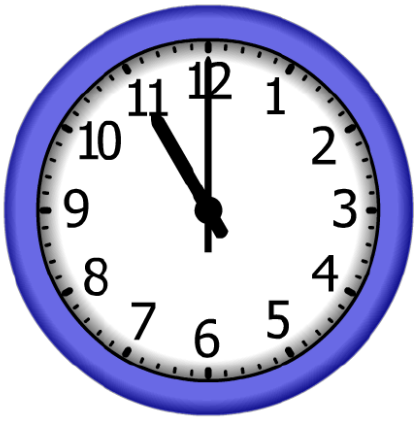

**Start Time**

**Elapsed Time?**

**4:00**

**End Time**

**3.**

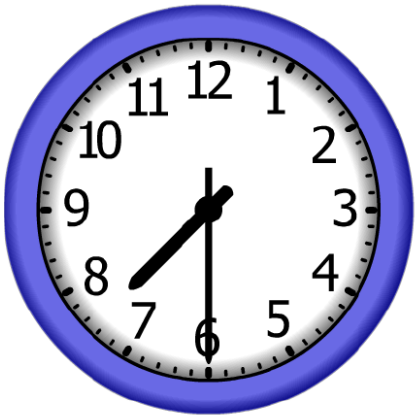

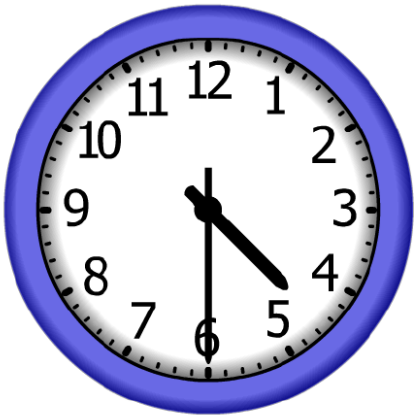

**Start Time**

**Elapsed Time?**

**9:00**

**End Time**

**Compliments of www.mathnook.com**