Name:_____ Date:_____

1.

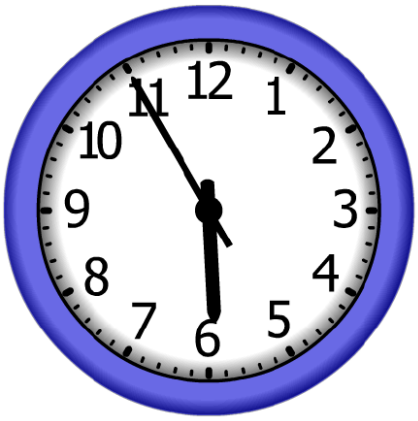

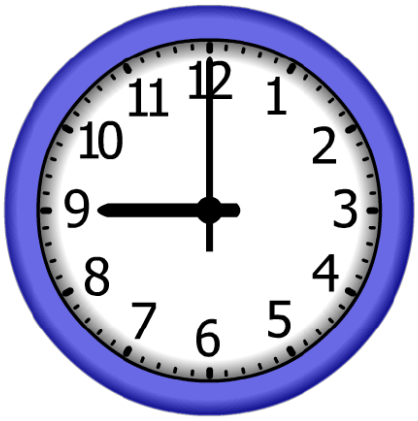

Start Time

Elapsed Time?

End Time

2.

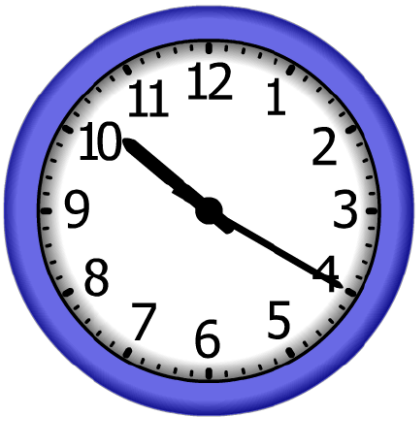

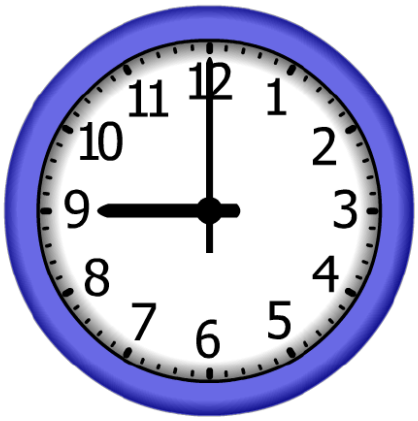

Start Time

Elapsed Time?

End Time

3.

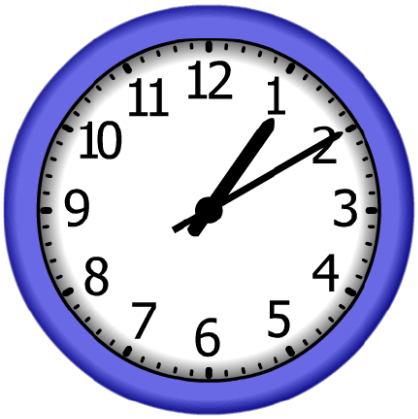

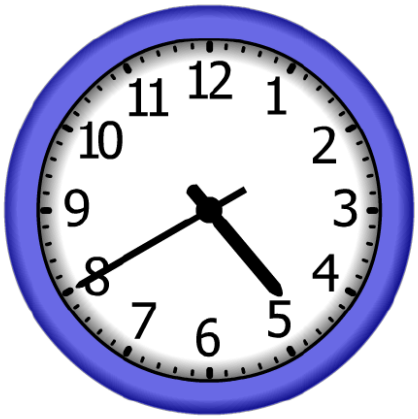

Start Time

Elapsed Time?

End Time

Compliments of www.mathnook.com

ANSWER KEY

1.

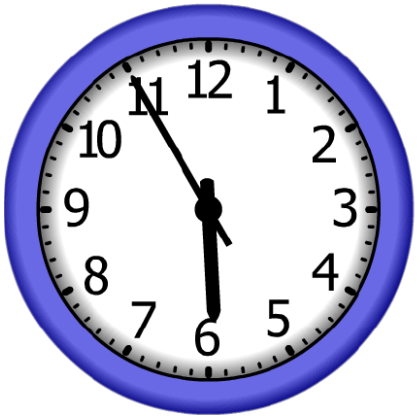

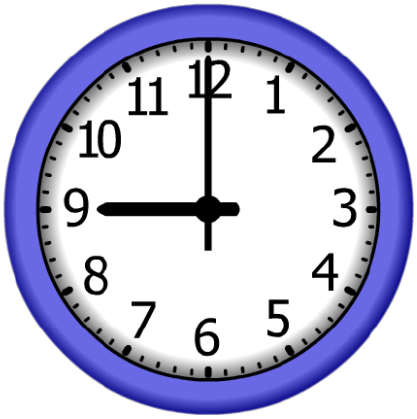

Start Time

Elapsed Time?

3:05

End Time

2.

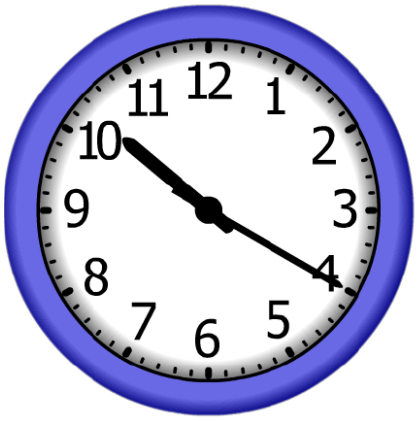

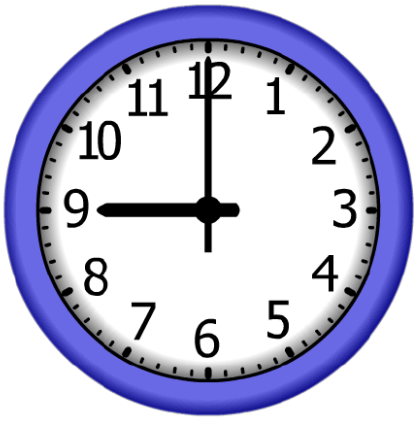

Start Time

Elapsed Time?

10:40

End Time

3.

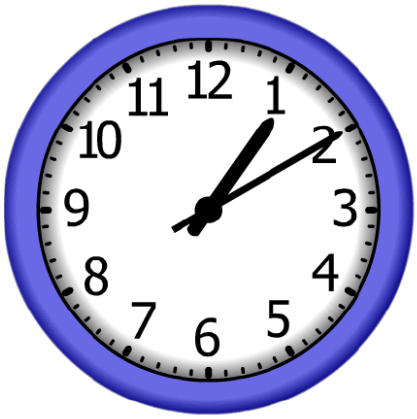

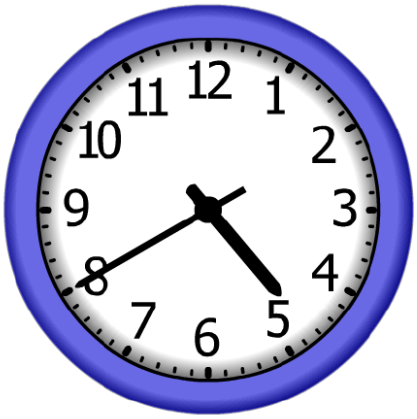

Start Time

Elapsed Time?

3:30

End Time

Compliments of www.mathnook.com