Name:_____ Date:_____

4.

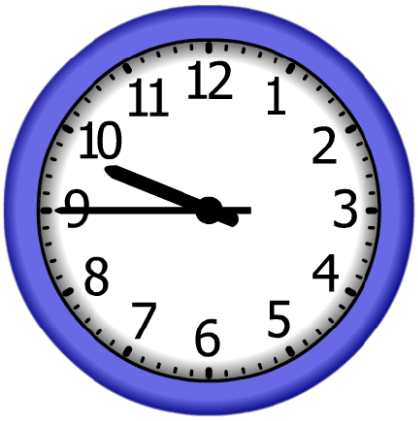

Start Time

Elapsed Time: **1:15**

End Time? _____

5.

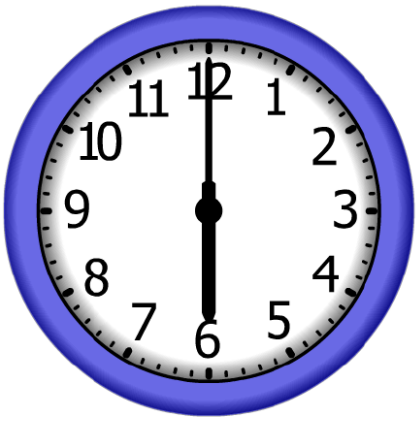

Start Time

Elapsed Time: **4:00**

End Time? _____

6.

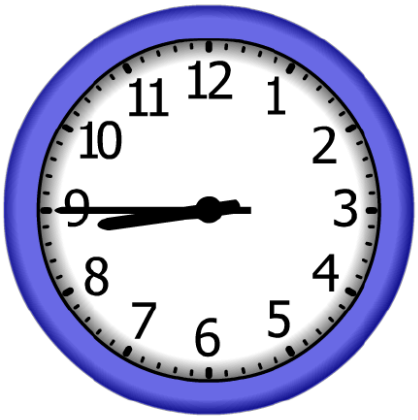

Start Time

Elapsed Time: **4:30**

End Time? _____

Compliments of www.mathnook.com

ANSWER KEY

4.

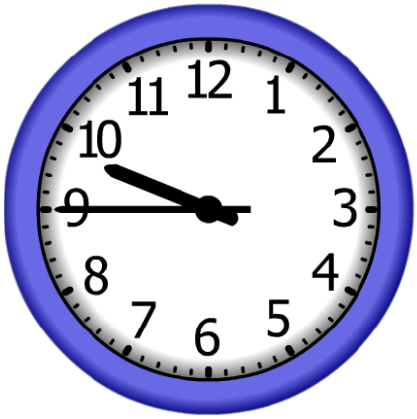

Start Time

Elapsed Time

1:15

End Time?

11:00

5.

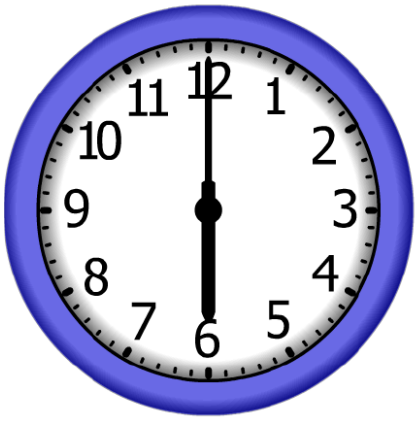

Start Time

Elapsed Time

4:00

End Time?

10:00

6.

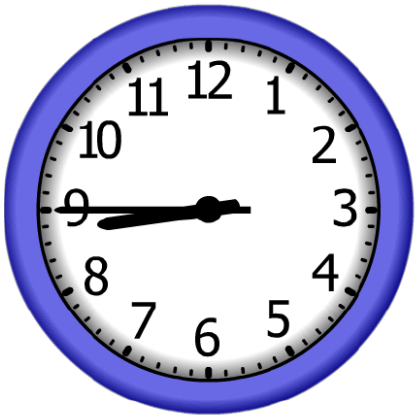

Start Time

Elapsed Time

4:30

End Time?

1:15

Compliments of www.mathnook.com