Name:_____ Date:_____

**4.**

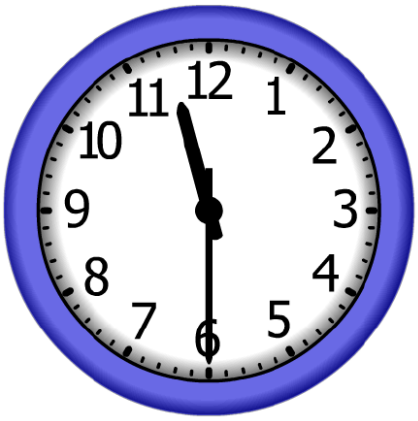

**Start Time**

**Elapsed Time**

**9:30**

**End Time?**

**5.**

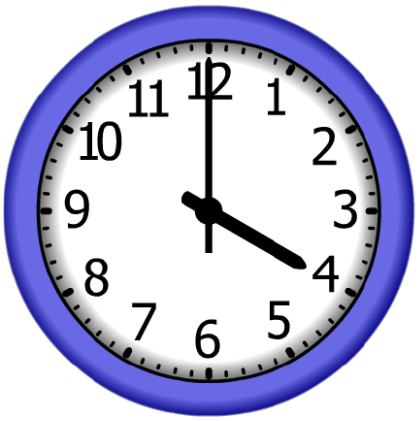

**Start Time**

**Elapsed Time**

**6:00**

**End Time?**

**6.**

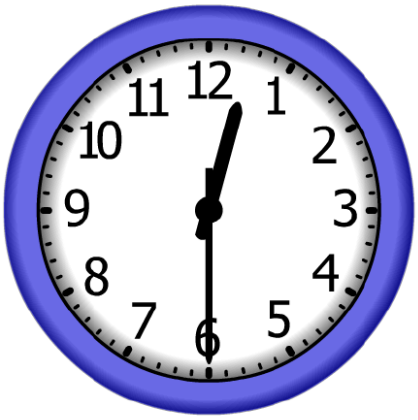

**Start Time**

**Elapsed Time**

**8:00**

**End Time?**

**Compliments of www.mathnook.com**

# ANSWER KEY

**4.**

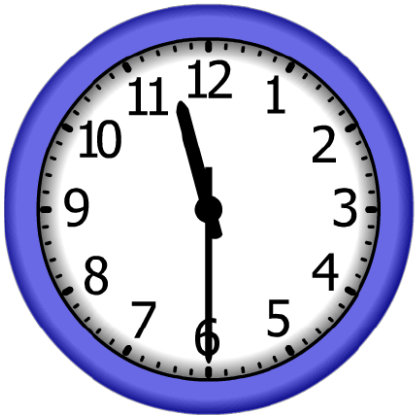

**Start Time**

**Elapsed Time**

**9:30**

**End Time?**

**9:00**

**5.**

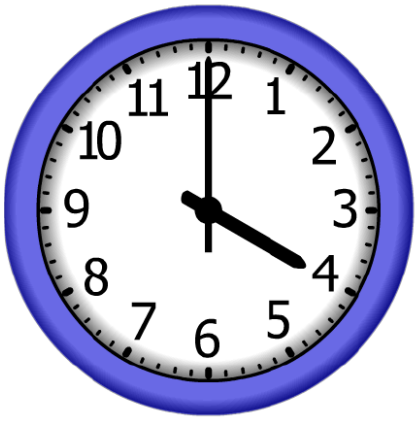

**Start Time**

**Elapsed Time**

**6:00**

**End Time?**

**10:00**

**6.**

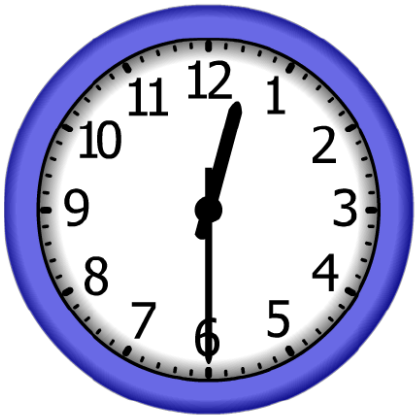

**Start Time**

**Elapsed Time**

**8:00**

**End Time?**

**8:30**

**Compliments of www.mathnook.com**