Name:_____ Date:_____

1.

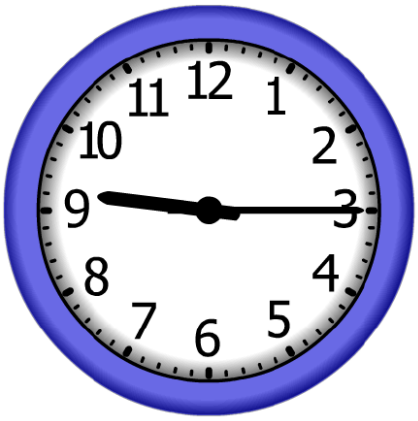

Start Time

Elapsed Time: 4:55

End Time? _____

2.

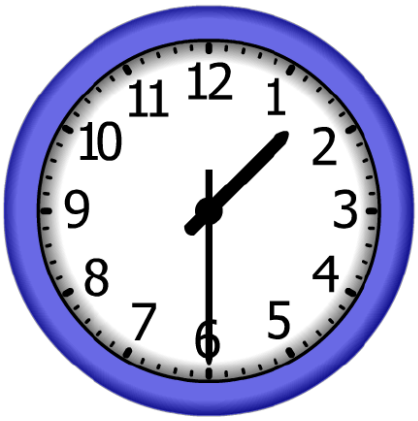

Start Time

Elapsed Time: 0:55

End Time? _____

3.

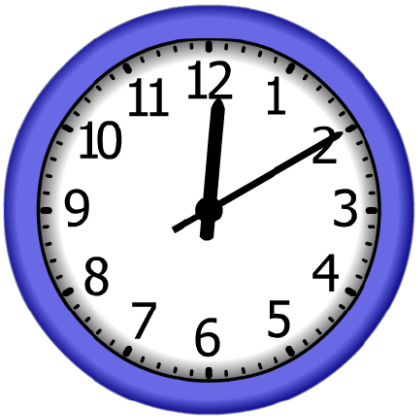

Start Time

Elapsed Time: 6:40

End Time? _____

Compliments of www.mathnook.com

ANSWER KEY

1.

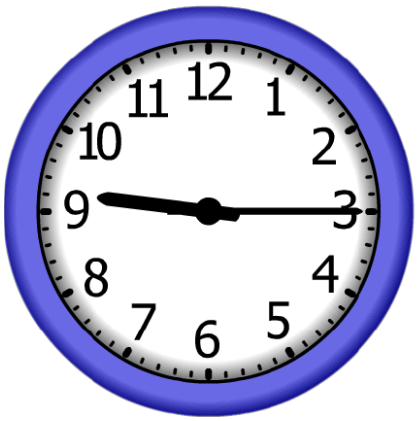

Start Time

Elapsed Time

4:55

End Time?

2:10

2.

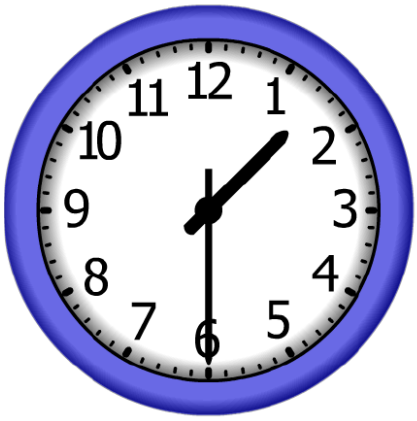

Start Time

Elapsed Time

0:55

End Time?

2:25

3.

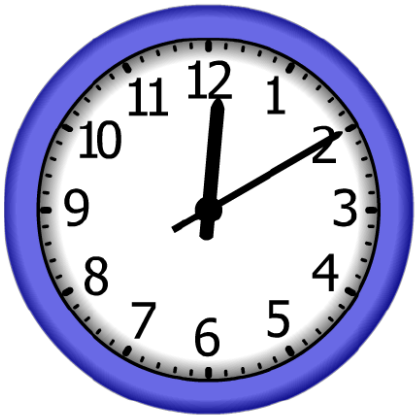

Start Time

Elapsed Time

6:40

End Time?

6:50

Compliments of www.mathnook.com