Name:_____ Date:_____

**4.**

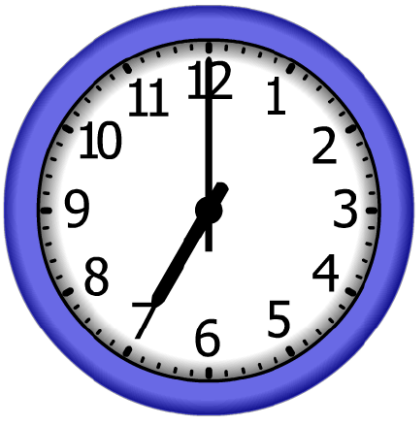

**Start Time**

**Elapsed Time?**

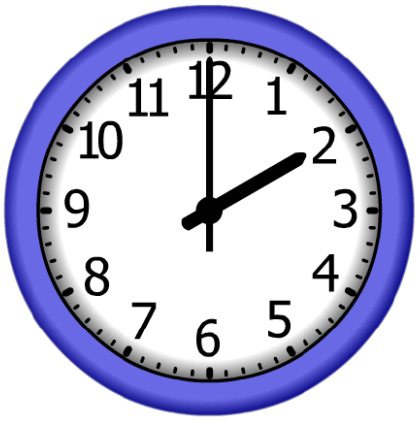

**End Time**

**5.**

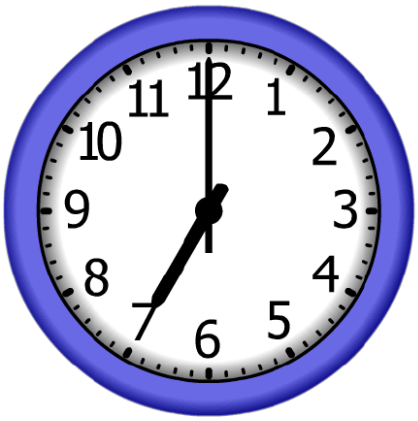

**Start Time**

**Elapsed Time?**

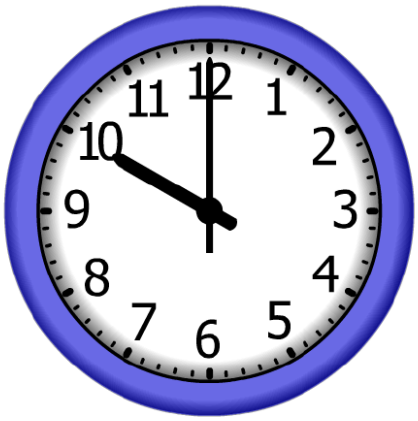

**End Time**

**6.**

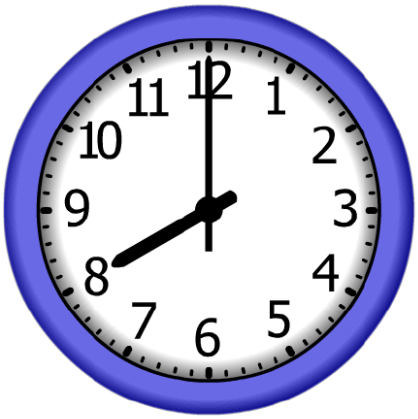

**Start Time**

**Elapsed Time?**

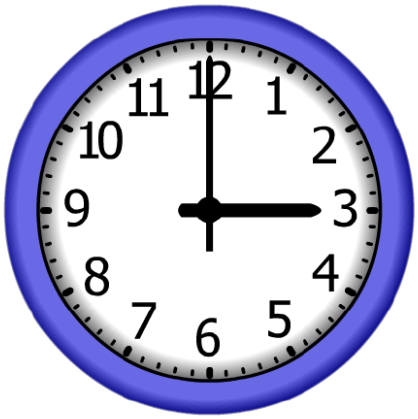

**End Time**

**Compliments of www.mathnook.com**

# ANSWER KEY

**4.**

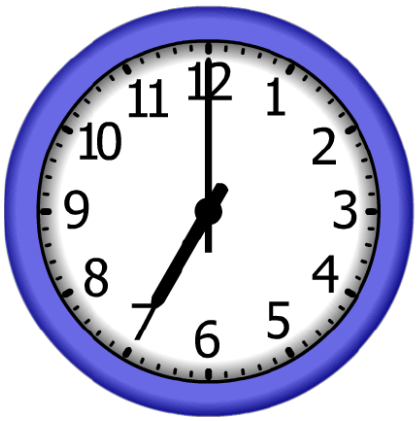

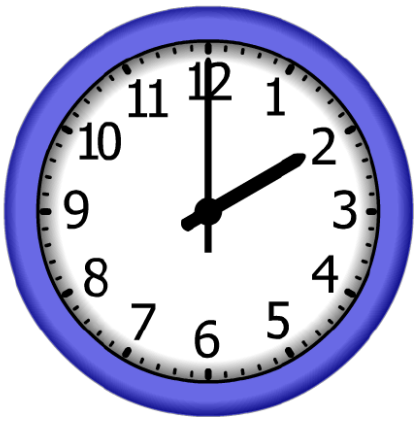

**Start Time**

**Elapsed Time?**

**7:00**

**End Time**

**5.**

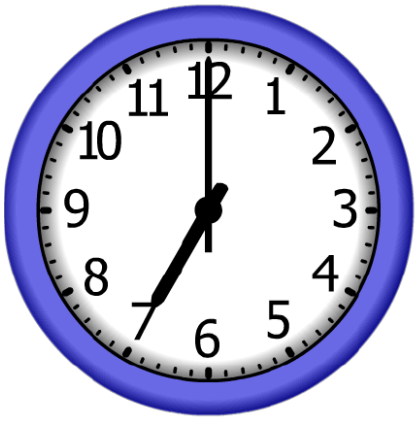

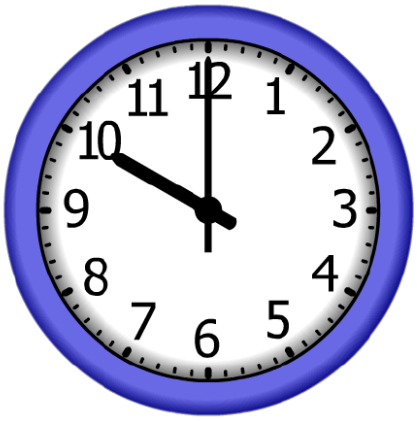

**Start Time**

**Elapsed Time?**

**3:00**

**End Time**

**6.**

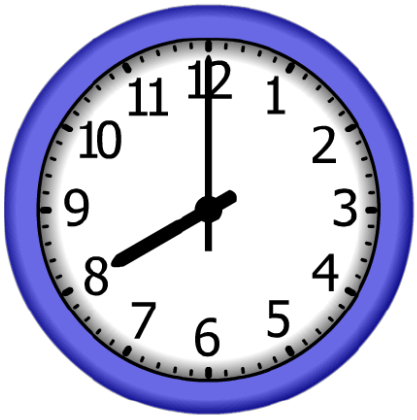

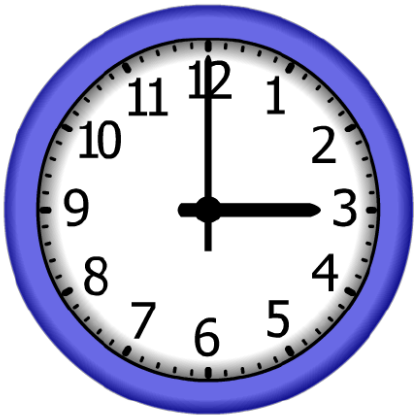

**Start Time**

**Elapsed Time?**

**7:00**

**End Time**

**Compliments of www.mathnook.com**