Name:_____ Date:_____

1.

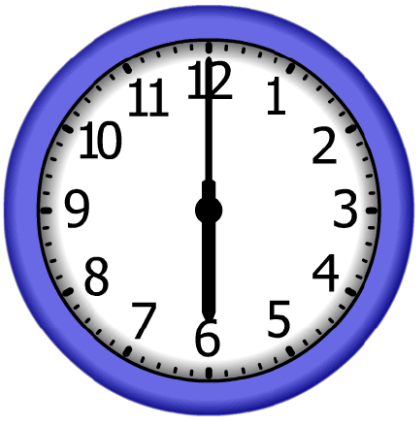

Start Time

Elapsed Time: 0:20

End Time?

2.

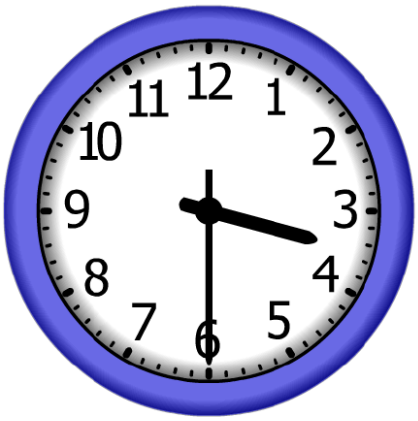

Start Time

Elapsed Time: 6:00

End Time?

3.

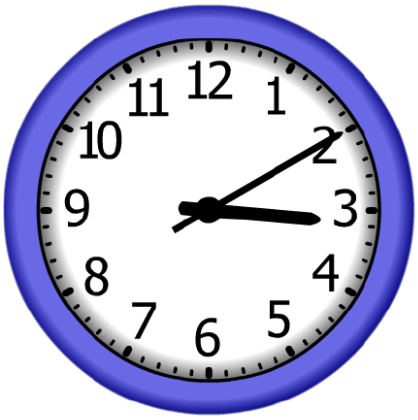

Start Time

Elapsed Time: 9:50

End Time?

Compliments of www.mathnook.com

# ANSWER KEY

**1.**

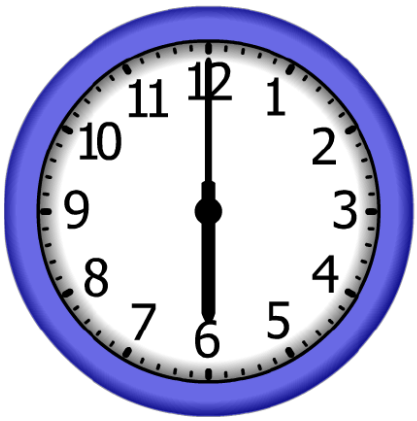

**Start Time**

**Elapsed Time**

**0:20**

**End Time?**

**6:20**

**2.**

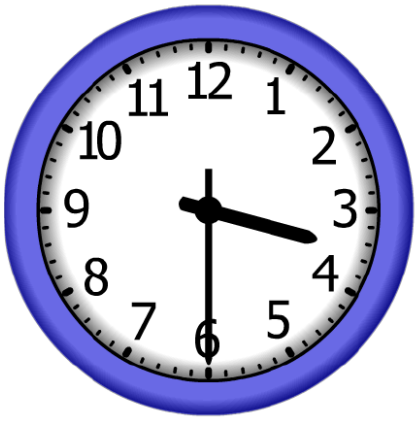

**Start Time**

**Elapsed Time**

**6:00**

**End Time?**

**9:30**

**3.**

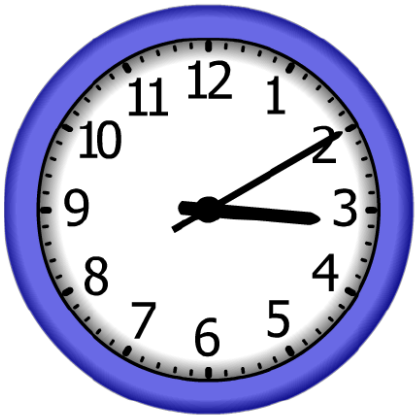

**Start Time**

**Elapsed Time**

**9:50**

**End Time?**

**1:00**

**Compliments of www.mathnook.com**