Name:_____ Date:_____

4.

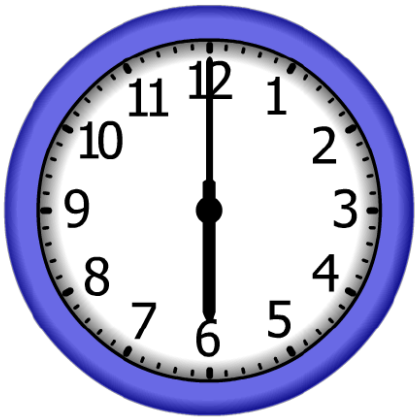

End Time

Start Time?

Elapsed Time

4:45

5.

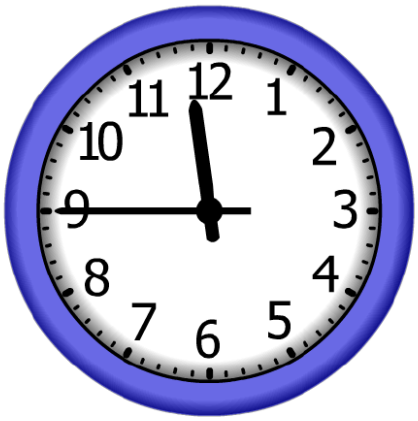

End Time

Start Time?

Elapsed Time

8:15

6.

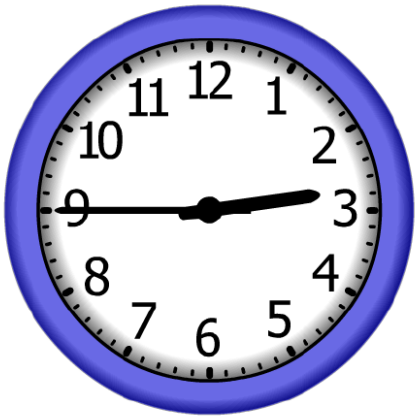

End Time

Start Time?

Elapsed Time

3:00

Compliments of www.mathnook.com

ANSWER KEY

4.

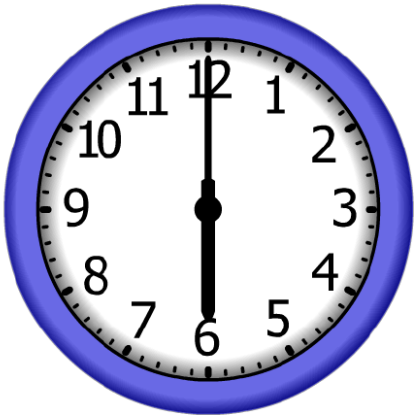

End Time

Start Time?

1:15

Elapsed Time

4:45

5.

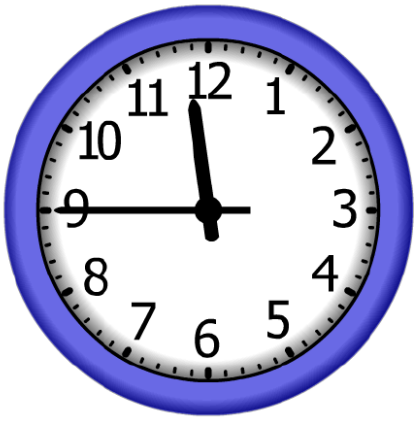

End Time

Start Time?

3:30

Elapsed Time

8:15

6.

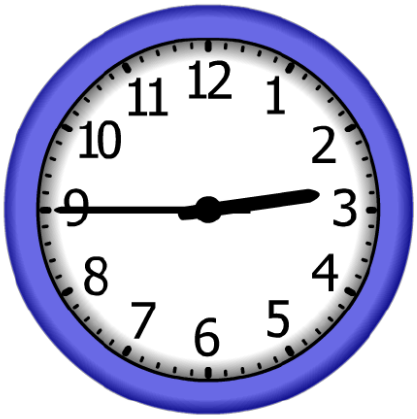

End Time

Start Time?

11:45

Elapsed Time

3:00

Compliments of www.mathnook.com