


4. Start Time




End Time



Elapsed Time?

5. Start Time

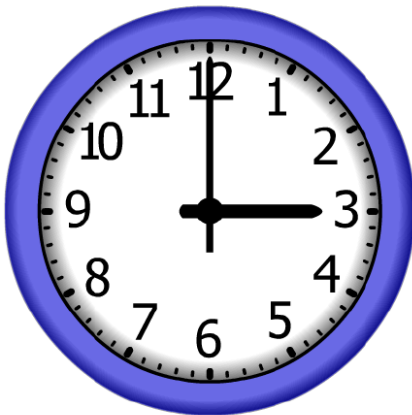


End Time




Elapsed Time?

6. Start Time



End Time



Elapsed Time?


ANSWER KEY

4.

Start Time



End Time




Elapsed Time?

11:30

5.

Start Time



End Time

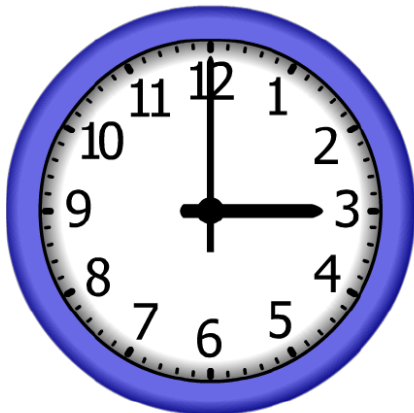


Elapsed Time?


11:30

6.

Start Time



End Time



Elapsed Time?

0:30