Name:_____ Date:_____

4.

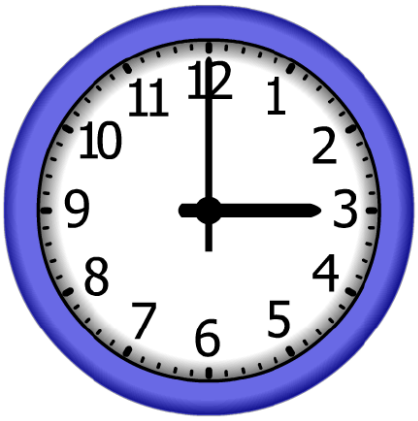

Start Time

Elapsed Time: **1:30**

End Time? _____

5.

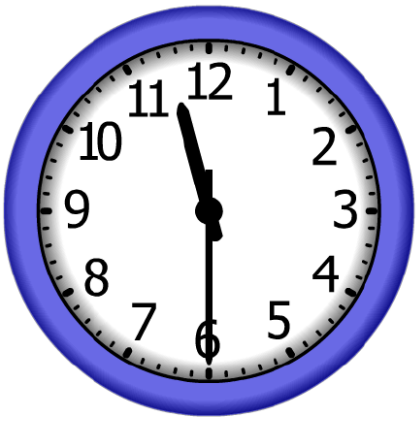

Start Time

Elapsed Time: **11:30**

End Time? _____

6.

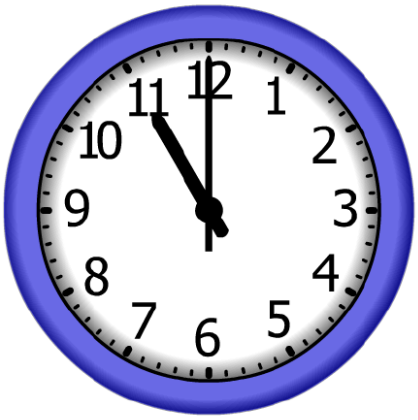

Start Time

Elapsed Time: **7:00**

End Time? _____

Compliments of www.mathnook.com

ANSWER KEY

4.

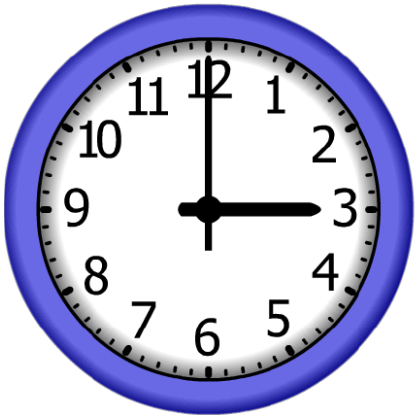

Start Time

Elapsed Time

1:30

End Time?

4:30

5.

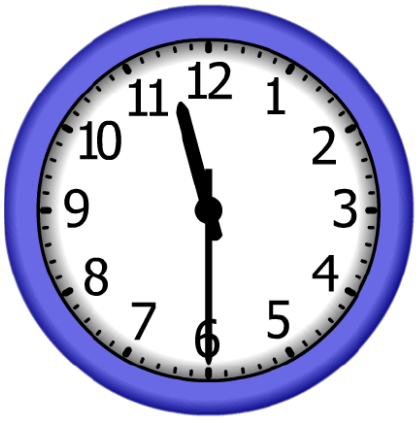

Start Time

Elapsed Time

11:30

End Time?

11:00

6.

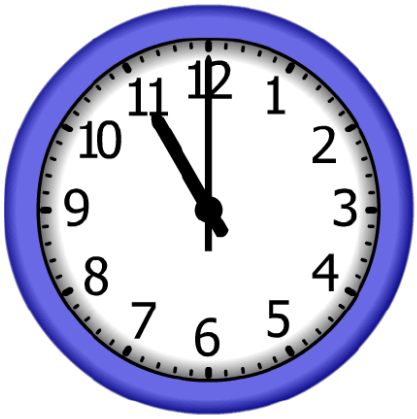

Start Time

Elapsed Time

7:00

End Time?

6:00

Compliments of www.mathnook.com