Name:_____ Date:_____

4.

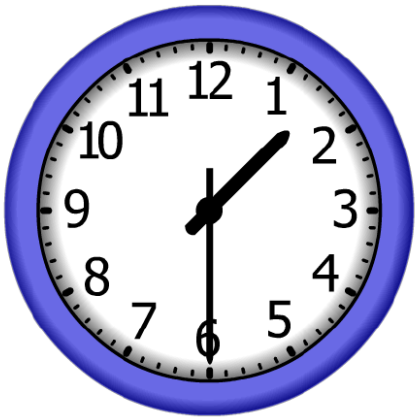

End Time

Start Time?

Elapsed Time

10:30

5.

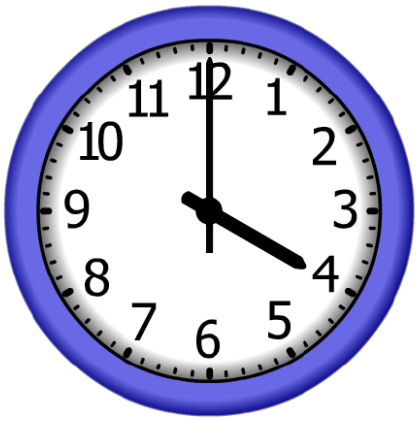

End Time

Start Time?

Elapsed Time

4:00

6.

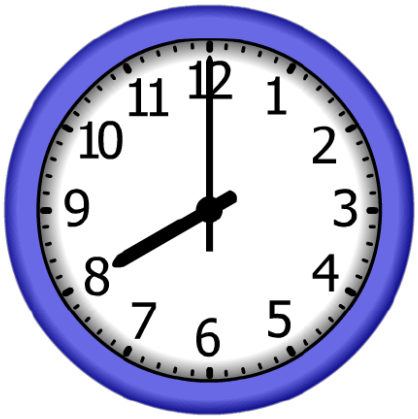

End Time

Start Time?

Elapsed Time

10:30

Compliments of www.mathnook.com

ANSWER KEY

4.

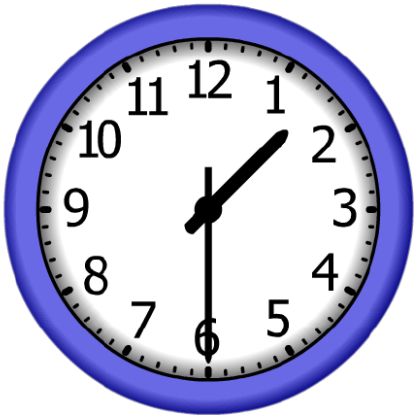

End Time

Start Time?

3:00

Elapsed Time

10:30

5.

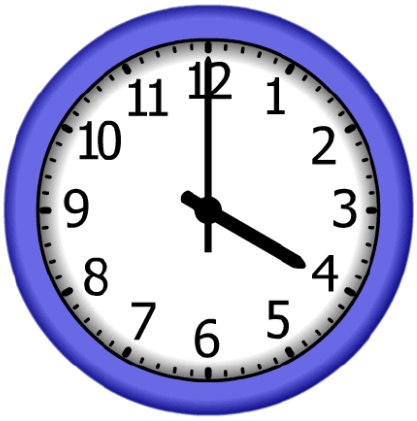

End Time

Start Time?

12:00

Elapsed Time

4:00

6.

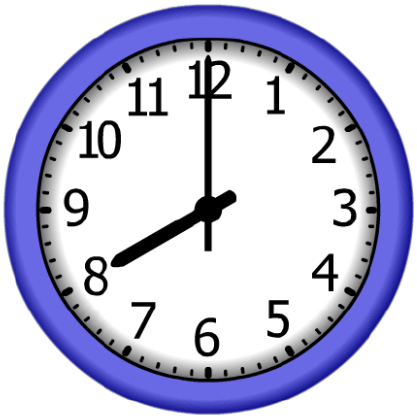

End Time

Start Time?

9:30

Elapsed Time

10:30

Compliments of www.mathnook.com