Name:_____ Date:_____

4.

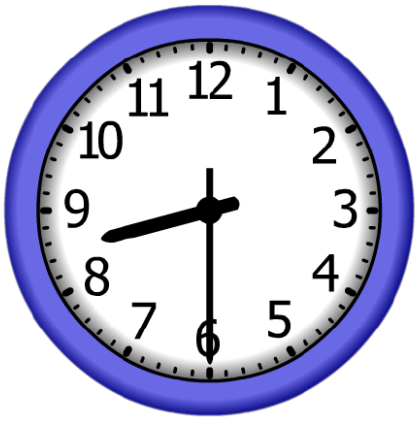

End Time

Start Time?

Elapsed Time

1:30

5.

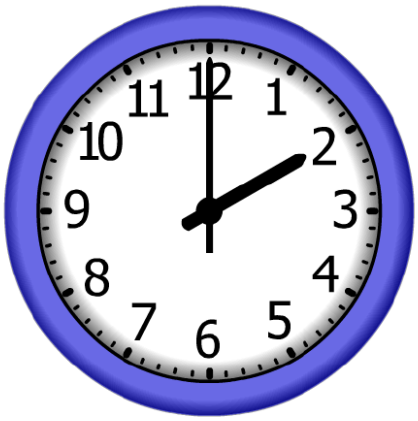

End Time

Start Time?

Elapsed Time

10:00

6.

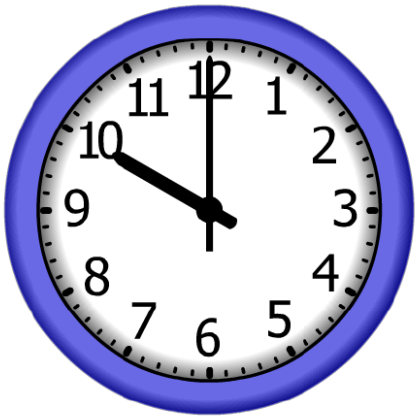

End Time

Start Time?

Elapsed Time

3:30

Compliments of www.mathnook.com

ANSWER KEY

4.

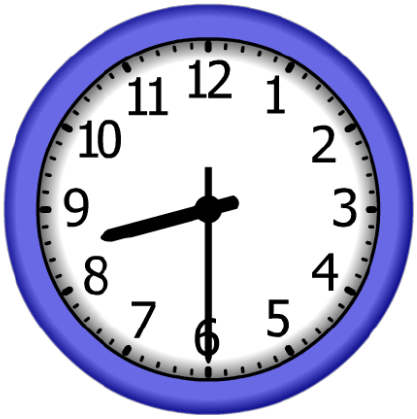

End Time

Start Time?

7:00

Elapsed Time

1:30

5.

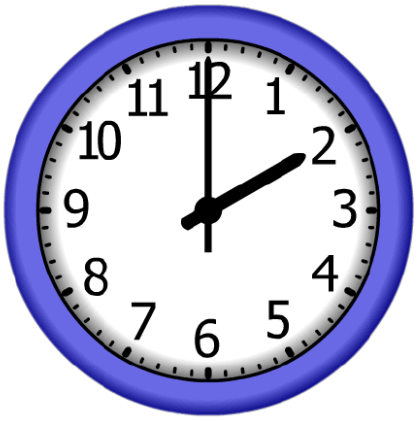

End Time

Start Time?

4:00

Elapsed Time

10:00

6.

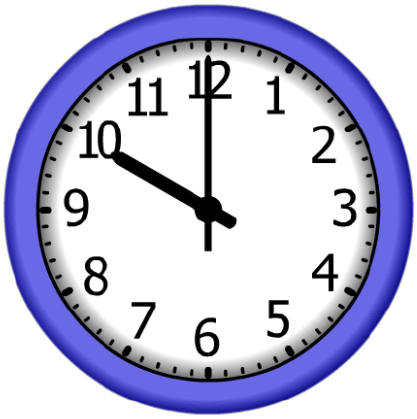

End Time

Start Time?

6:30

Elapsed Time

3:30

Compliments of www.mathnook.com