Name:_____ Date:_____

4.

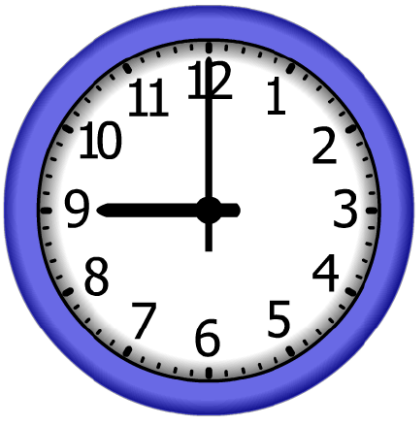

Start Time

Elapsed Time

3:15

End Time?

5.

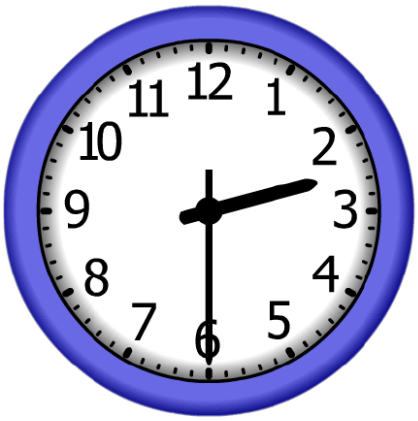

Start Time

Elapsed Time

6:15

End Time?

6.

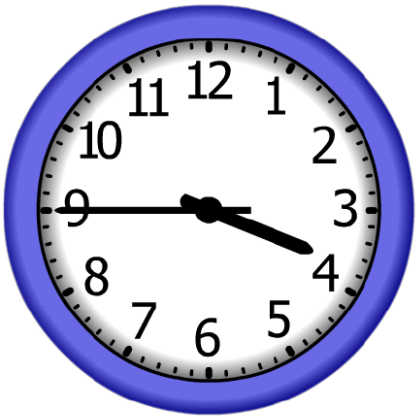

Start Time

Elapsed Time

6:30

End Time?

Compliments of www.mathnook.com

ANSWER KEY

4.

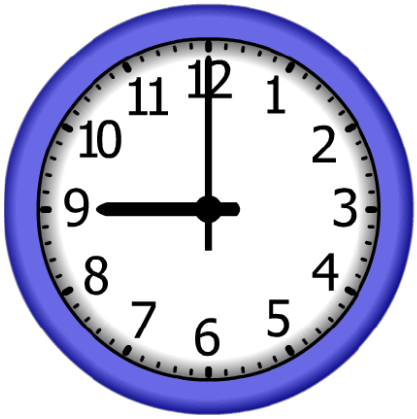

Start Time

Elapsed Time

3:15

End Time?

12:15

5.

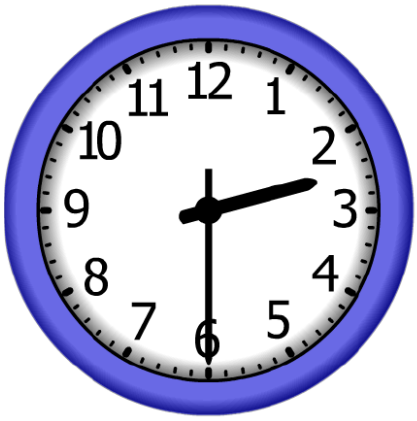

Start Time

Elapsed Time

6:15

End Time?

8:45

6.

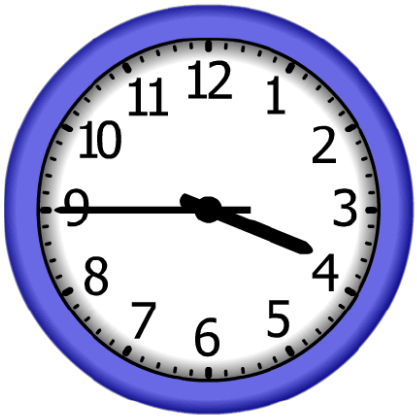

Start Time

Elapsed Time

6:30

End Time?

10:15

Compliments of www.mathnook.com