Name:_____ Date:_____

1.

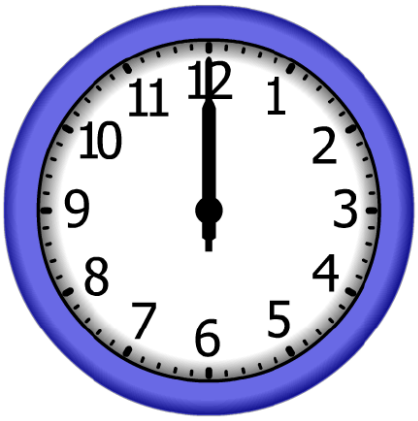

Start Time

Elapsed Time: 0:30

End Time? _____

2.

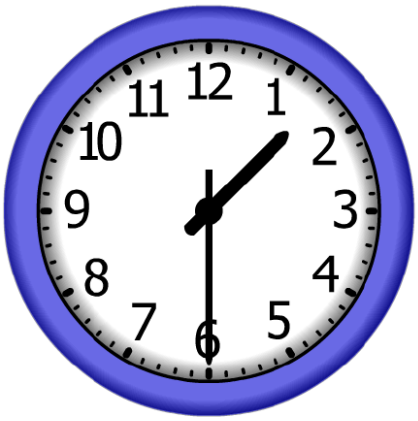

Start Time

Elapsed Time: 0:30

End Time? _____

3.

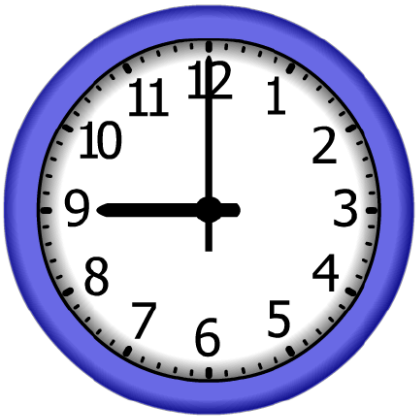

Start Time

Elapsed Time: 11:00

End Time? _____

Compliments of www.mathnook.com

ANSWER KEY

1.

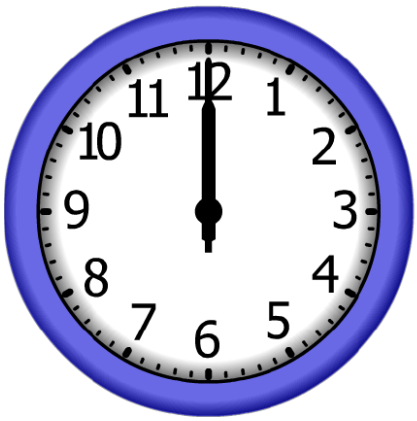

Start Time

Elapsed Time

0:30

End Time?

12:30

2.

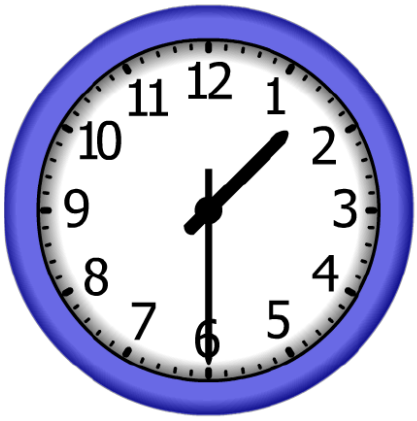

Start Time

Elapsed Time

0:30

End Time?

2:00

3.

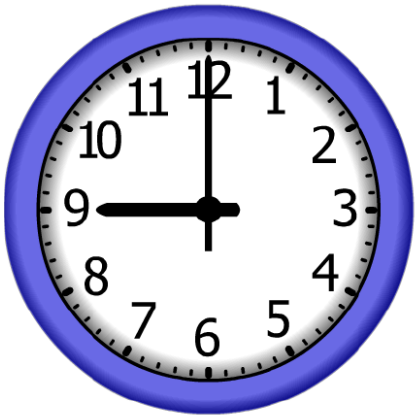

Start Time

Elapsed Time

11:00

End Time?

8:00

Compliments of www.mathnook.com