Name:_____ Date:_____

**1.**

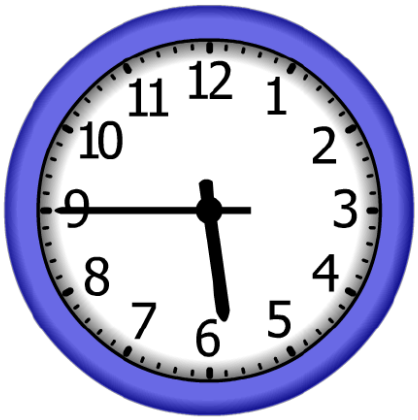

End Time

Start Time? [ ]

Elapsed Time [ 9:00 ]

**2.**

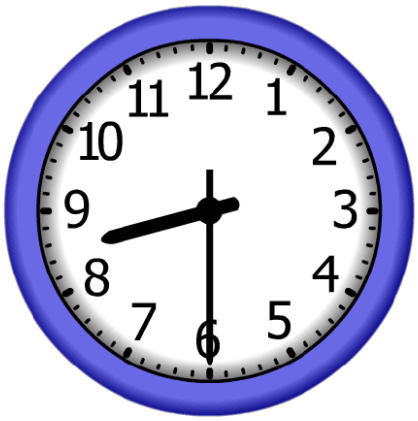

End Time

Start Time? [ ]

Elapsed Time [ 8:30 ]

**3.**

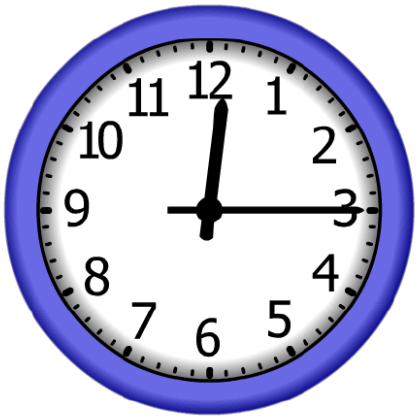

End Time

Start Time? [ ]

Elapsed Time [ 8:30 ]

Compliments of www.mathnook.com

# ANSWER KEY

**1.**

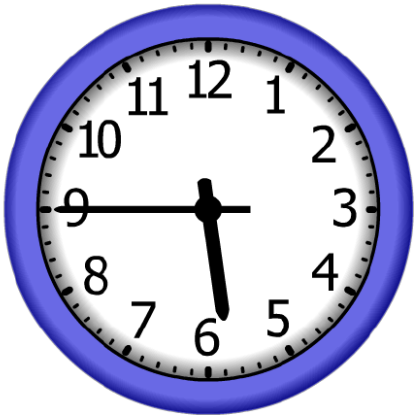

**End Time**

**Start Time?**

**8:45**

**Elapsed Time**

**9:00**

**2.**

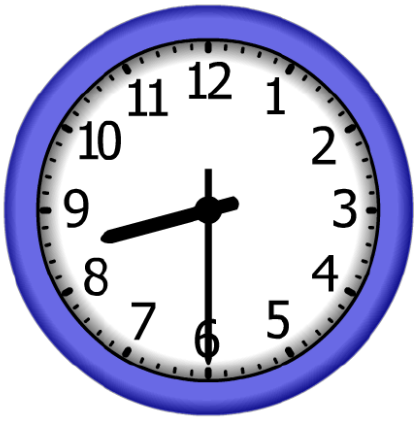

**End Time**

**Start Time?**

**12:00**

**Elapsed Time**

**8:30**

**3.**

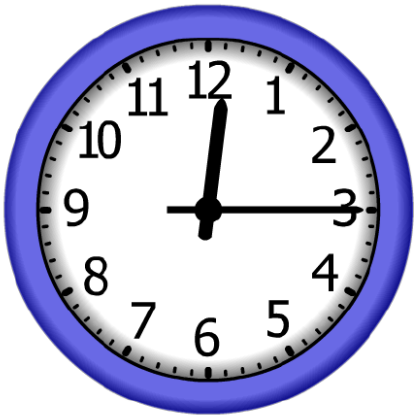

**End Time**

**Start Time?**

**3:45**

**Elapsed Time**

**8:30**

**Compliments of www.mathnook.com**