Name:_____ Date:_____

Reading a Tape Measure

1. 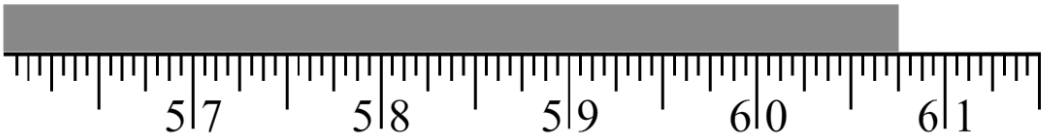

_____

2. 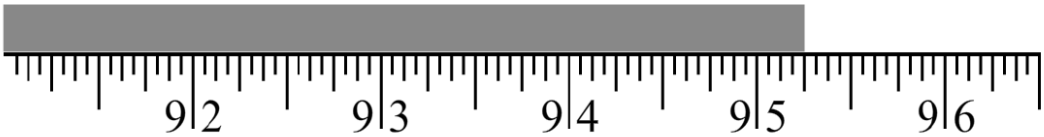

_____

3. 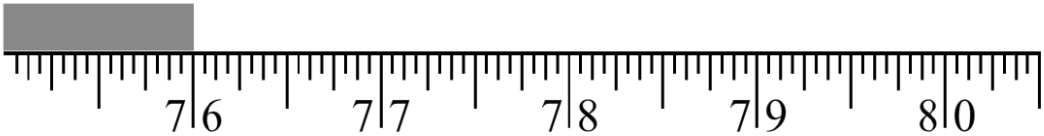

_____

4. 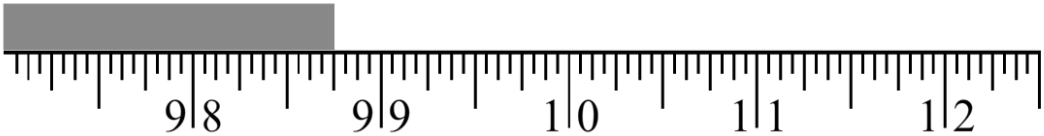

_____

5. 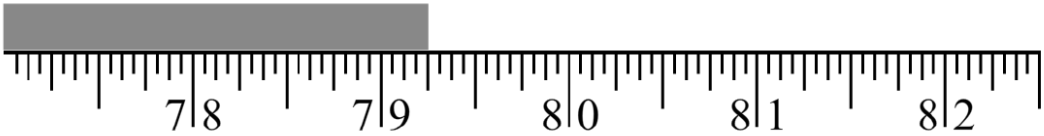

_____

6. 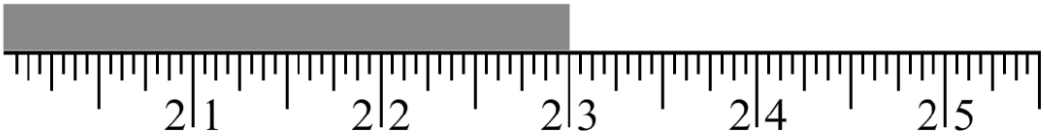

_____

7. 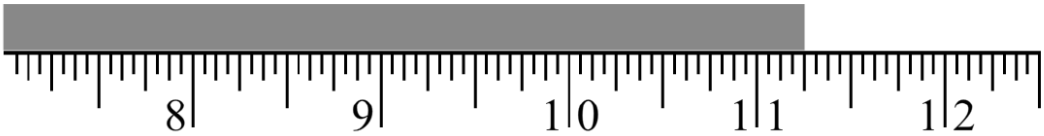

_____

8. 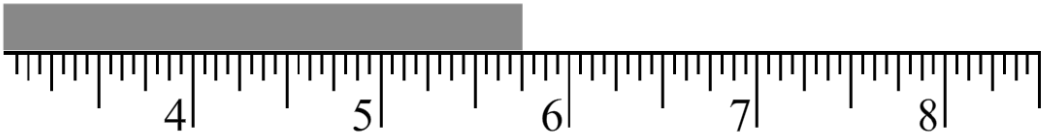

_____

Answer Key

Reading a Tape Measure

1. 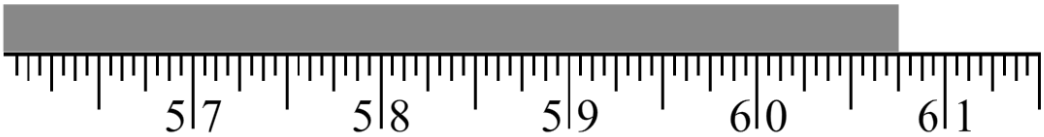

5 ft $\frac{3}{4}$ in

2. 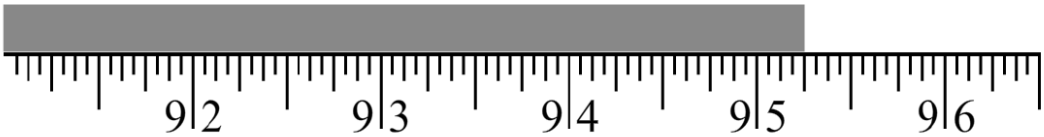

7 ft 11 $\frac{1}{4}$ in

3. 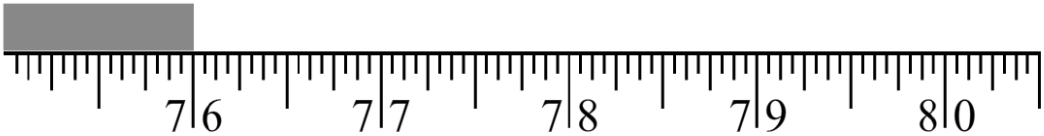

6 ft 4 in

4. 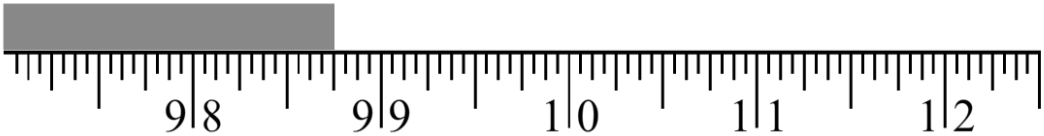

8 ft 2 $\frac{3}{4}$ in

5. 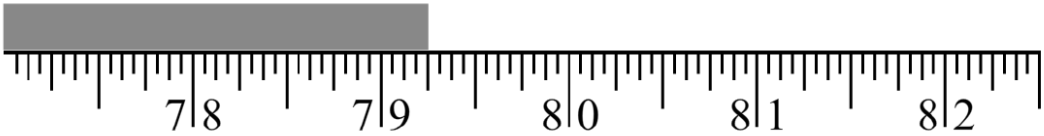

6 ft 7 $\frac{1}{4}$ in

6. 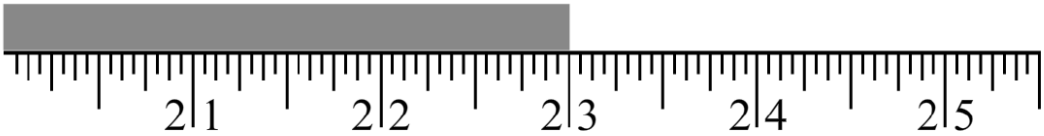

1 ft 11 in

7. 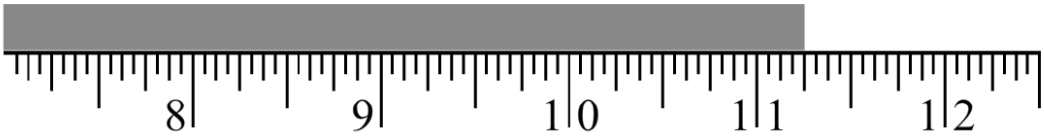

11 $\frac{1}{4}$ in

8. 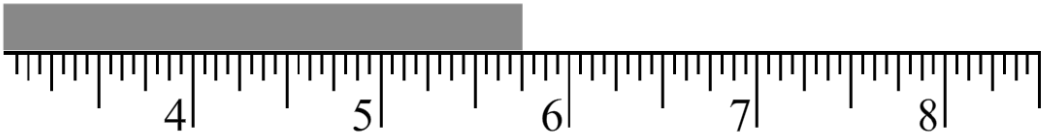

5 $\frac{3}{4}$ in